SJAKKPASS

Trussel

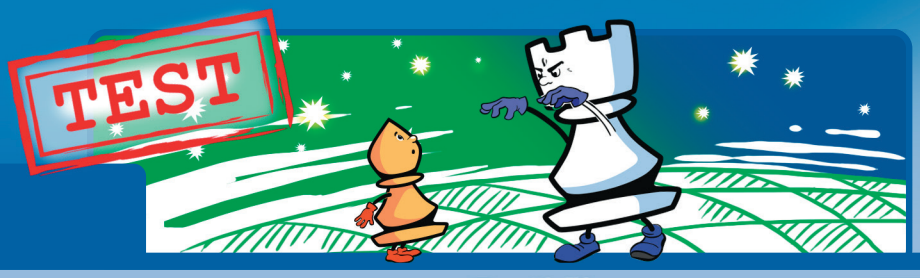

Hvit i trekket. Gjør et trekk som truer å slå en svart brikke. Pass på at du angriper den svarte brikken fra et trygt felt.

1

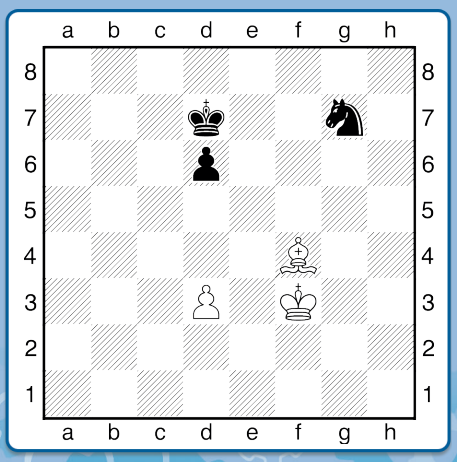

2

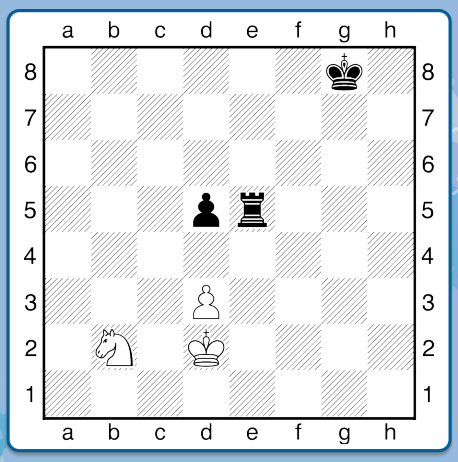

3

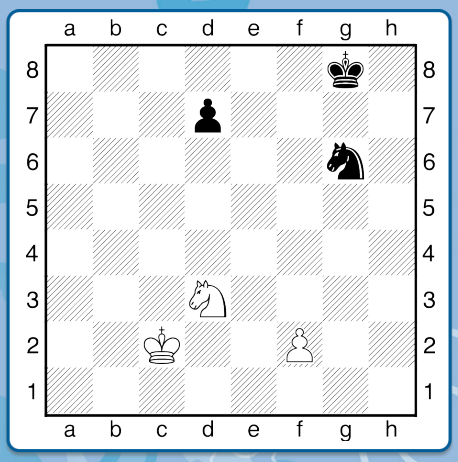

4

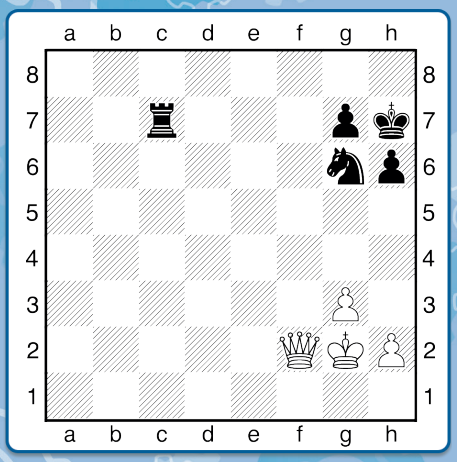

5

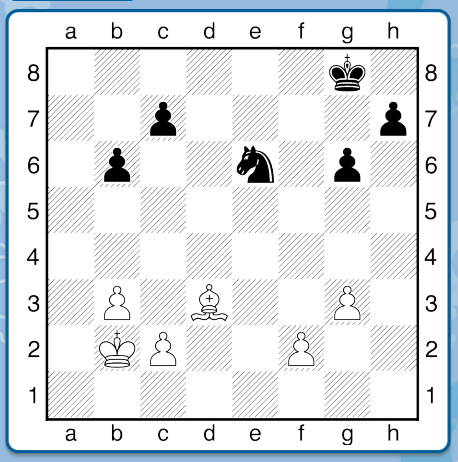

6

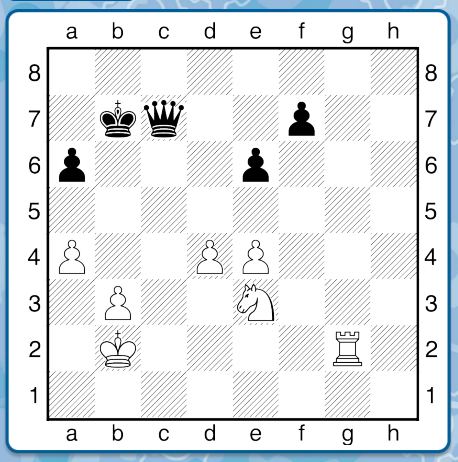

7

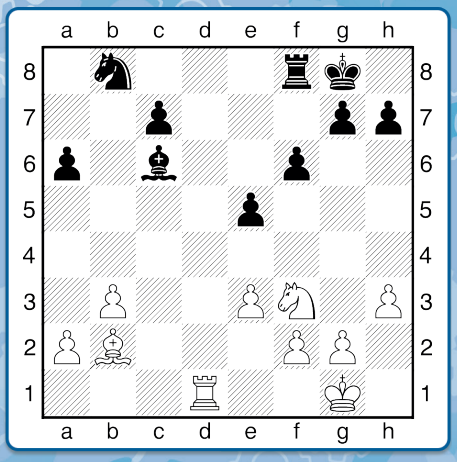

8

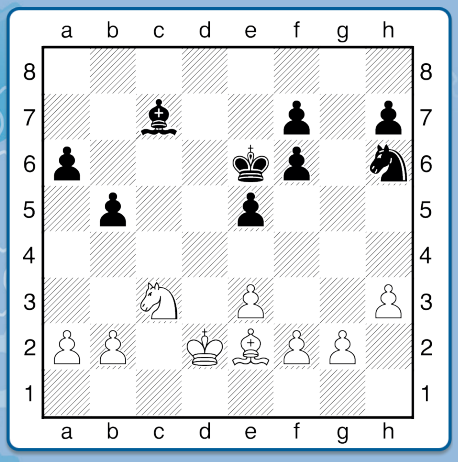

9

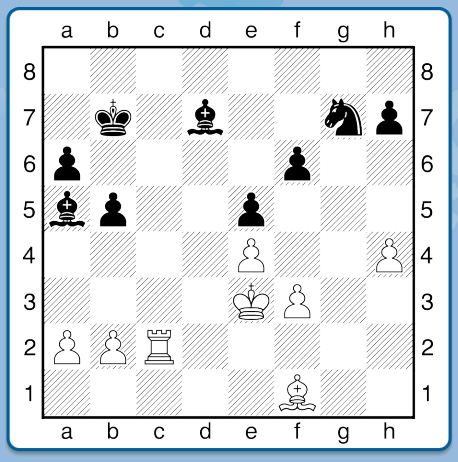

SJAKKPASS

Trussel

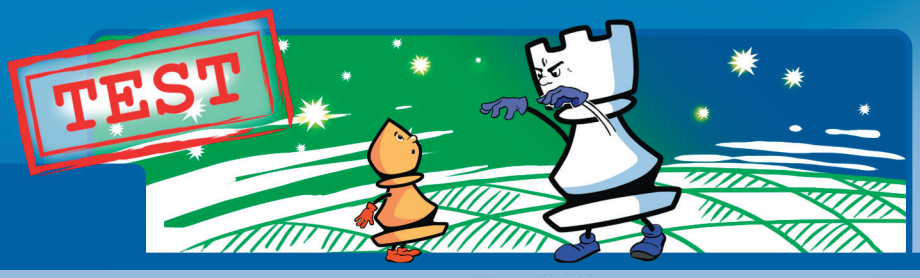

Svart i trekket. Gjør et trekk som truer å slå en svart brikke. Pass på at du angriper den svarte brikken fra et trygt felt.

1

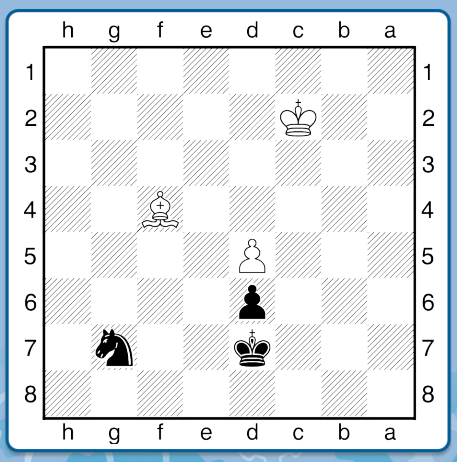

2

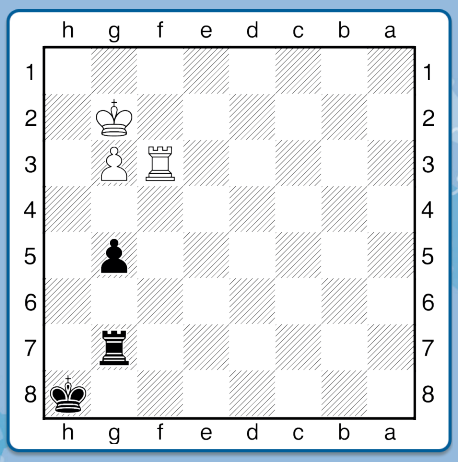

3

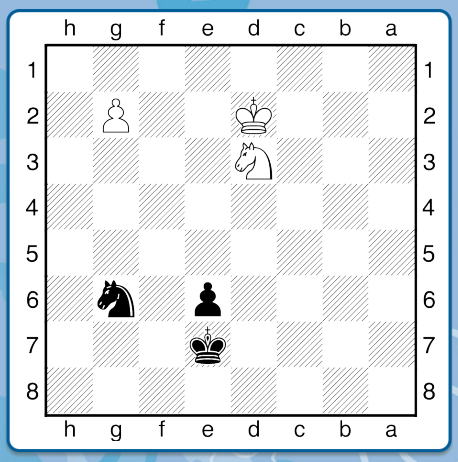

4

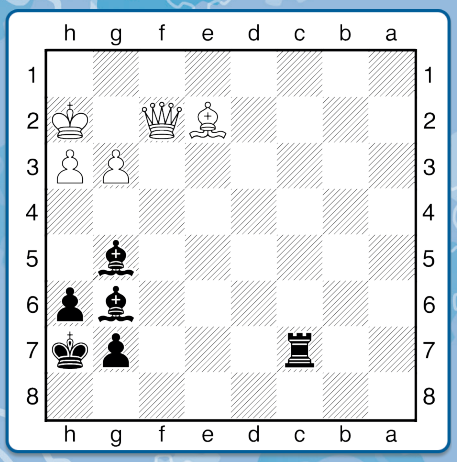

5

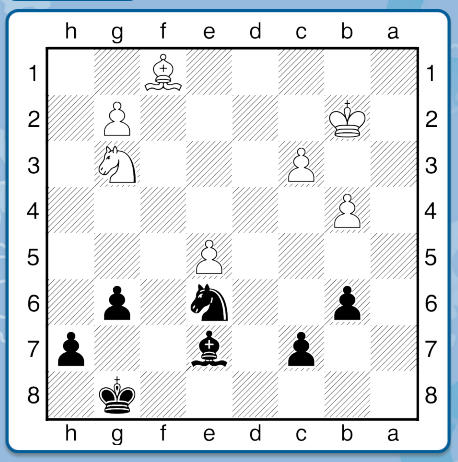

6

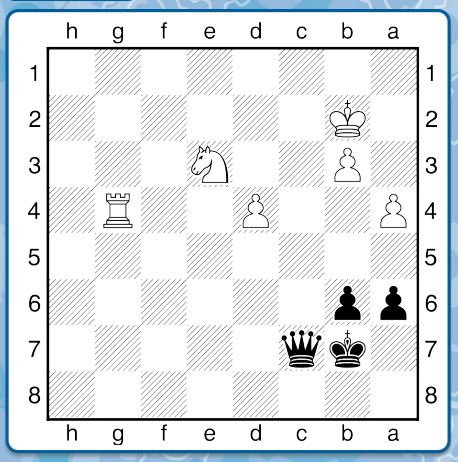

7

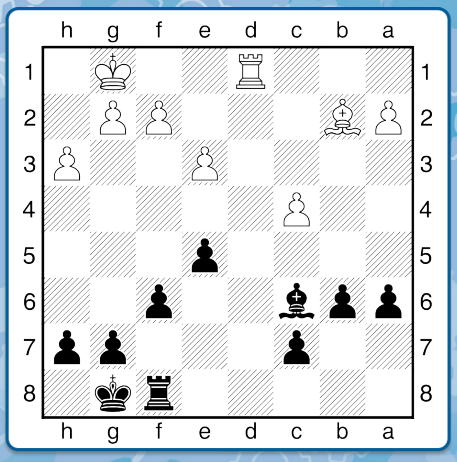

8

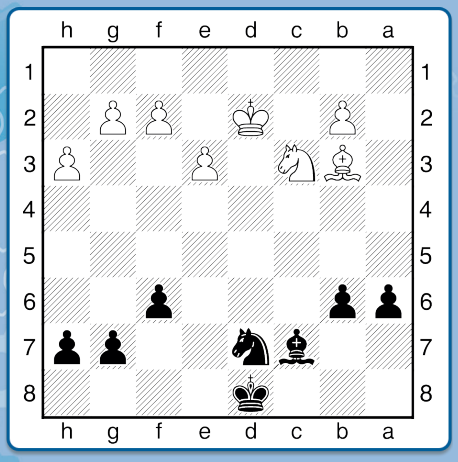

9

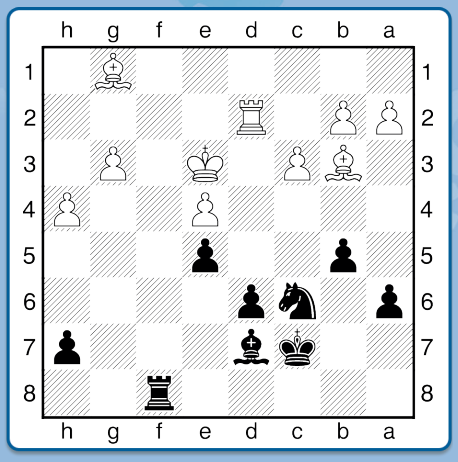

SJAKKPASS

TEST

Forsvar mot trussel

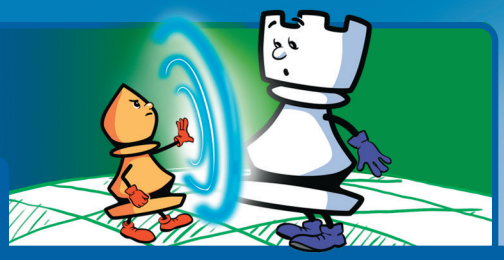

Hvit i trekket. Tegn en ring rundt din brikke som er truet. Tegn et trekk som forsvarer den.

1

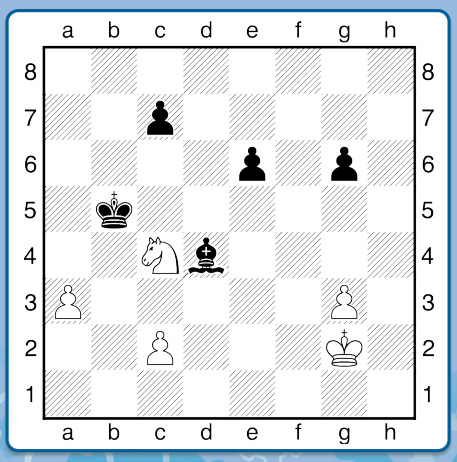

2

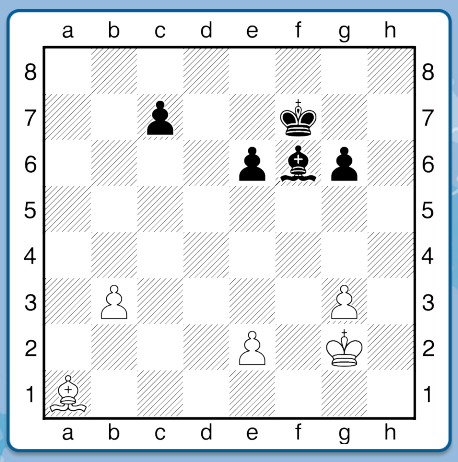

3

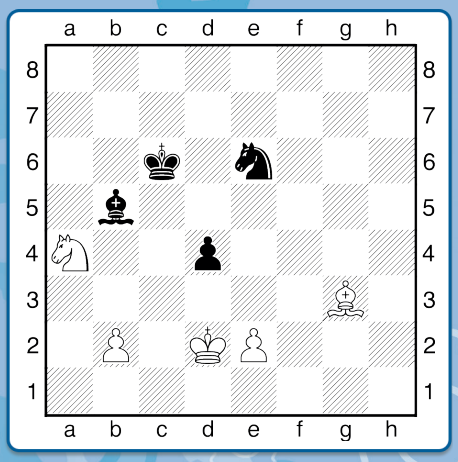

4

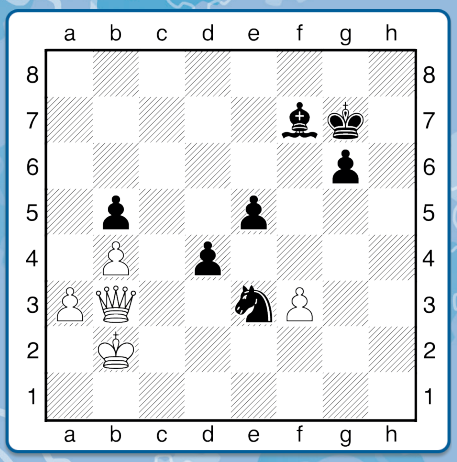

5

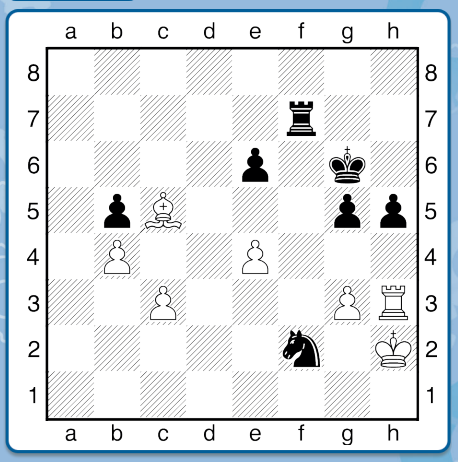

6

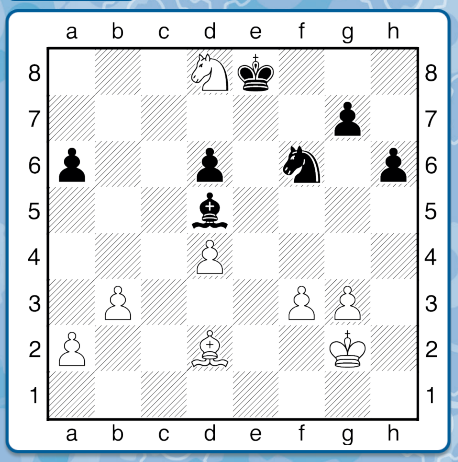

7

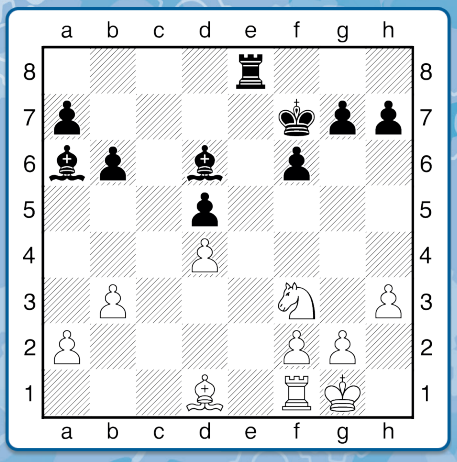

8

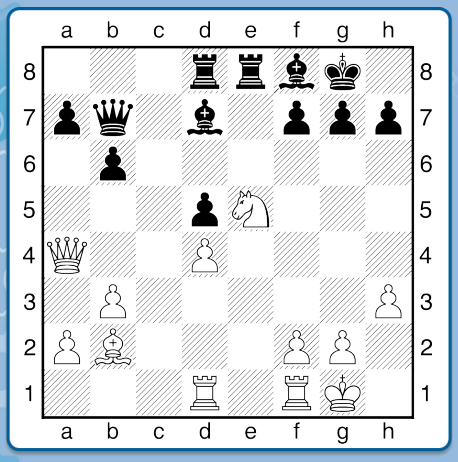

9

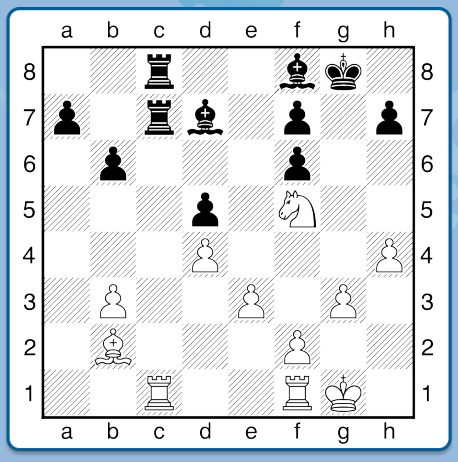

SJAKKPASS

TEST

Forsvar mot trussel

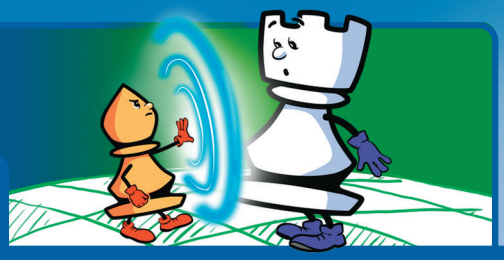

Svart i trekket. Tegn en ring rundt din brikke som er truet. Tegn et trekk som forsvarer den.

1

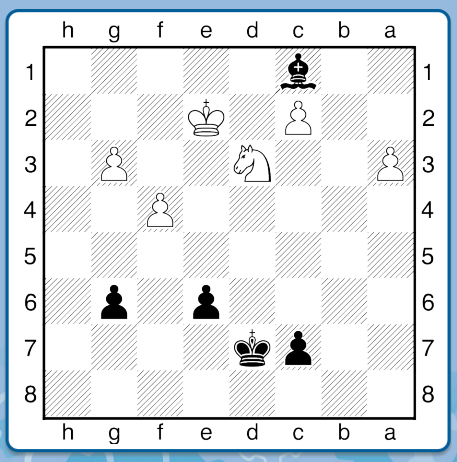

2

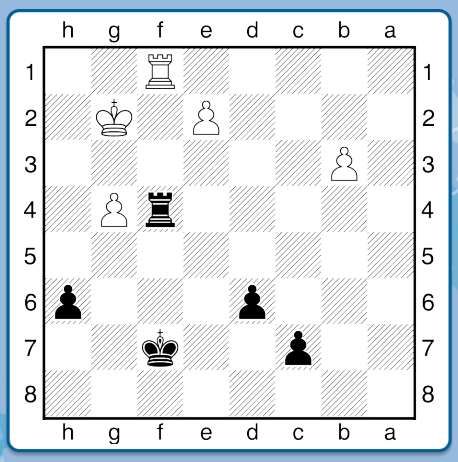

3

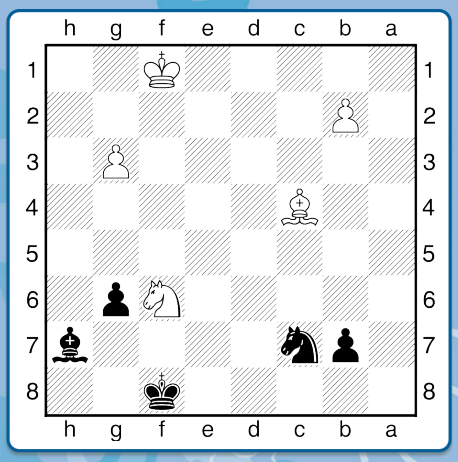

4

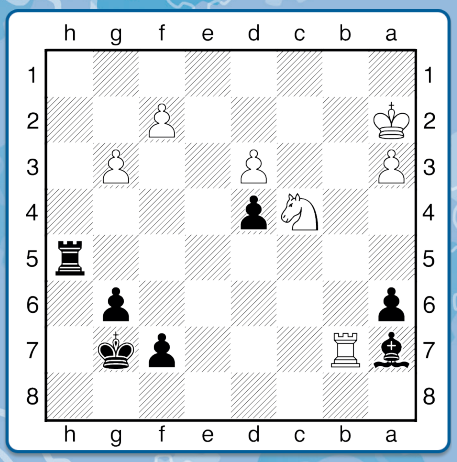

5

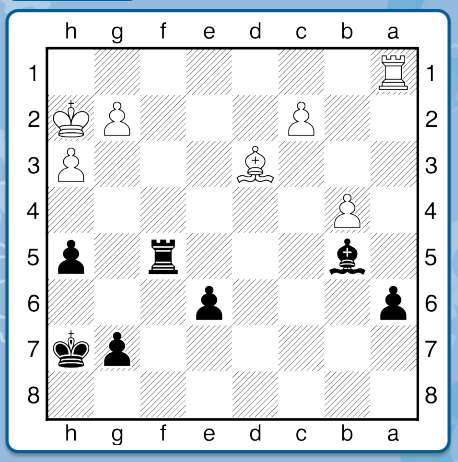

6

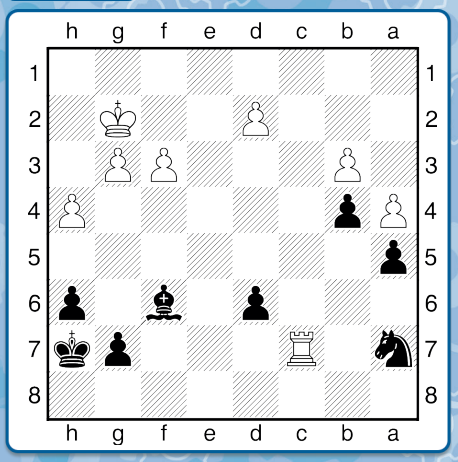

7

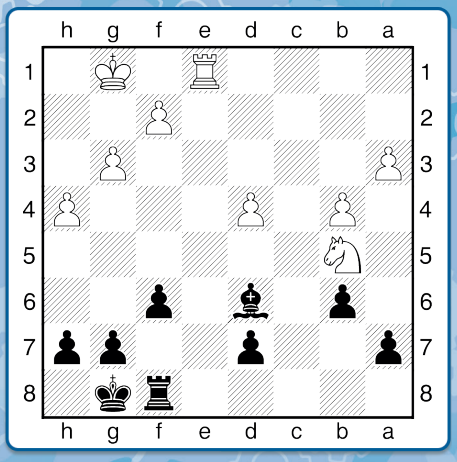

8

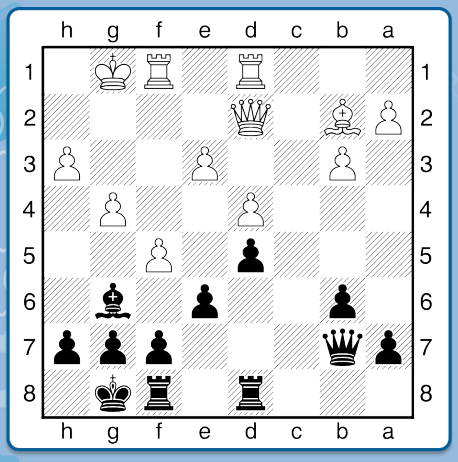

9

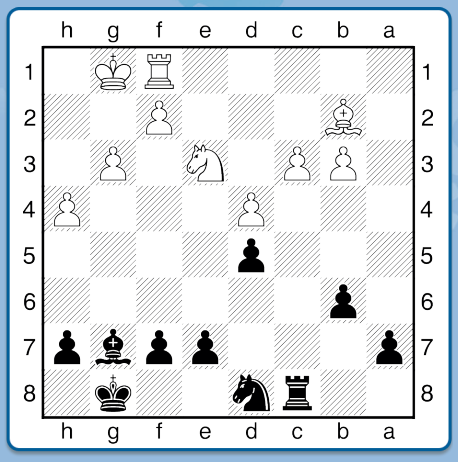

TEST TRUSSEL

Eneste rikig løsning i hver oppgave.

1 🔥	1. Lh6	4 🔥🔥	1. Db6	7 🔥🔥🔥	1. La3
2 🔥	1. d4	5 🔥🔥	1. Lc4	8 🔥🔥🔥	1. Ld3
3 🔥	1. c5	6 🔥🔥	1. Tc2	9 🔥🔥🔥	1. Tg2

Eneste rikig løsning i hver oppgave.

1 🔥	1... Sh5	4 🔥🔥	1... Tf7	7 🔥🔥🔥	1... La4
2 🔥	1... g4	5 🔥🔥	1... Lh4	8 🔥🔥🔥	1... Sc5
3 🔥	1... Sh4	6 🔥🔥	1... De7	9 🔥🔥🔥	1... Tf1

TEST FORSVAR MOT TRUSSEL

Eneste rikig løsning i hver oppgave.

1 🔥	1. Sd2	4 🔥🔥	1. Dd3	7 🔥🔥🔥	1. Te1
2 🔥	1. Lxf6	5 🔥🔥	1. Lxf2	8 🔥🔥🔥	1. Sxd7
3 🔥	1. b3	6 🔥🔥	1. La5	9 🔥🔥🔥	1. g4

Eneste rikig løsning i hver oppgave.

1 🔥	1... Lxa3	4 🔥🔥	1... Lc5	7 🔥🔥🔥	1... Lb8
2 🔥	1... Txf1	5 🔥🔥	1... Lxd3	8 🔥🔥🔥	1... exf5
3 🔥	1... Kg7	6 🔥🔥	1... Ld4	9 🔥🔥🔥	1... e6